تم تحميل هذا الملف من موقع تلاميذي www.talamidi.com

AXE DE SYMETRIE D'UNE FIGURE — **EXERCICES 6E**

CORRIGE – M. QUET

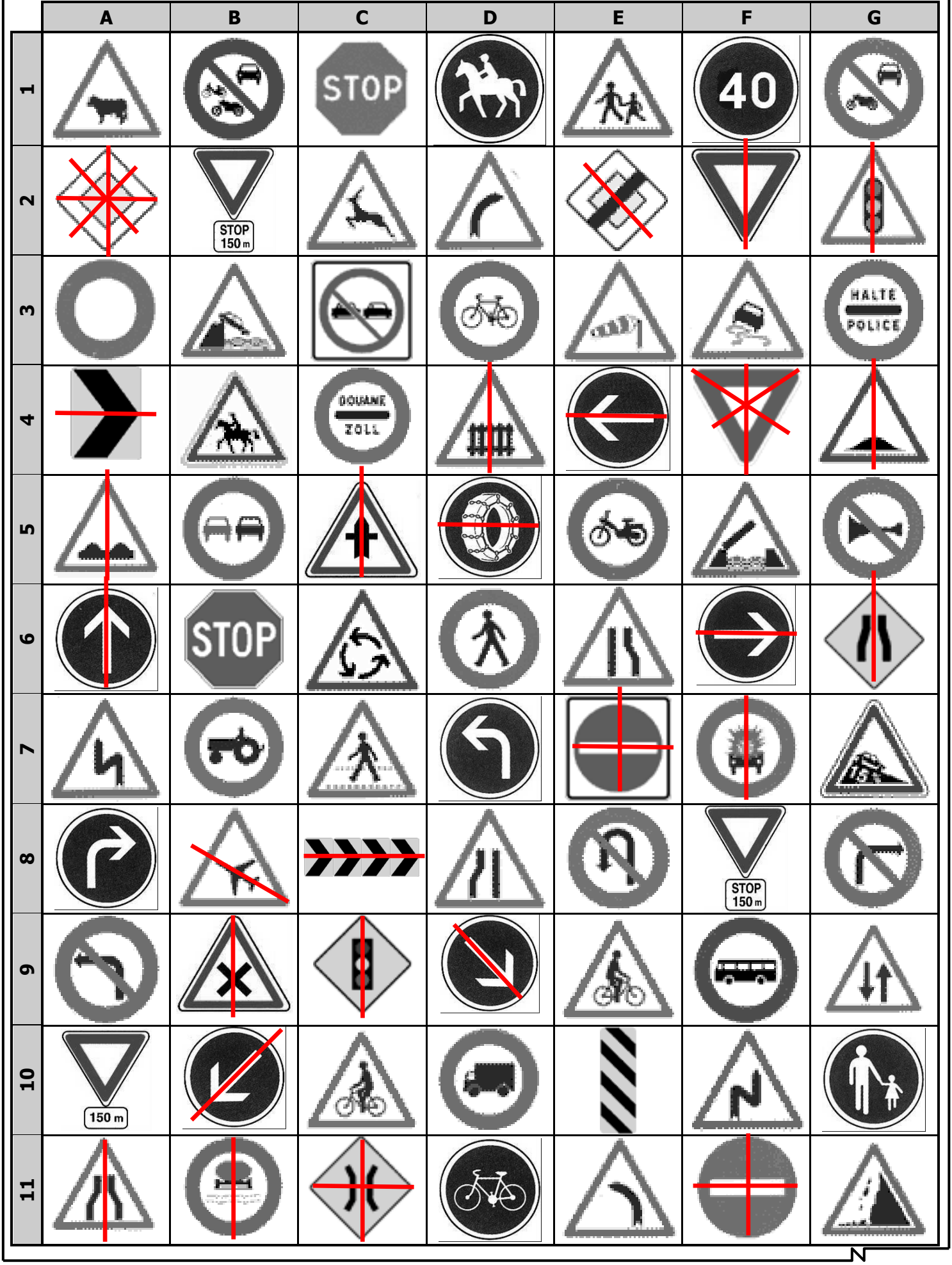

NB : Le panneau en A3 comporte une infinité d'axes de symétrie.